Microscope Lab Name: _____ per.____

Confirm that you know the parts of a microscope by working with a partner, quizzing each other, until you are proficient, and you understand how *magnification multiplies*.

Sketch each of your **5 specimens** at the highest power possible for cell visibility. Indicate the magnification power next to your sketch. <u>You must receive a stamp for all 5 specimens for full lab credit.</u>

1.

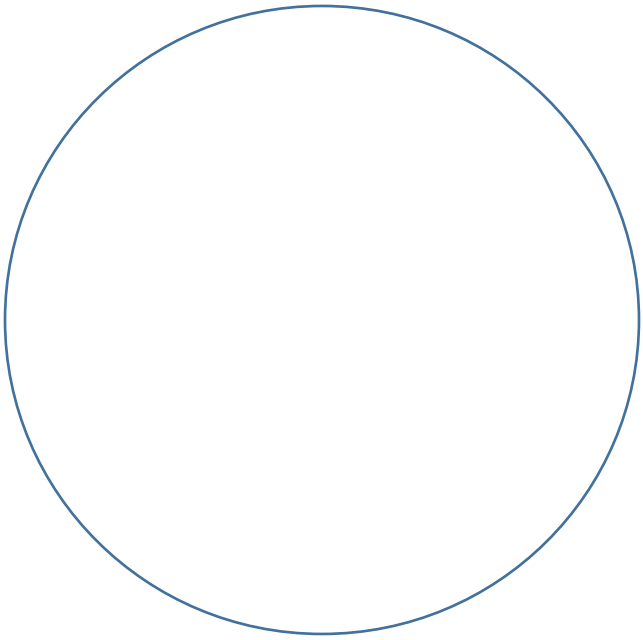

Crossed hairs (human)

2.

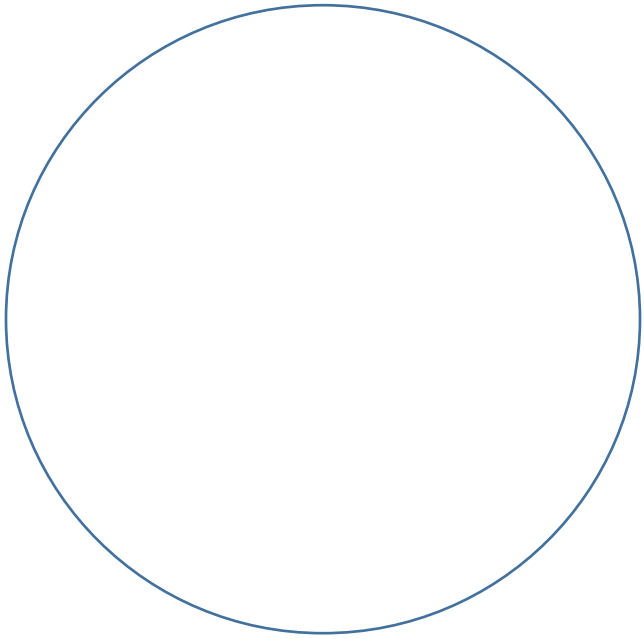

Elodea plant

3.

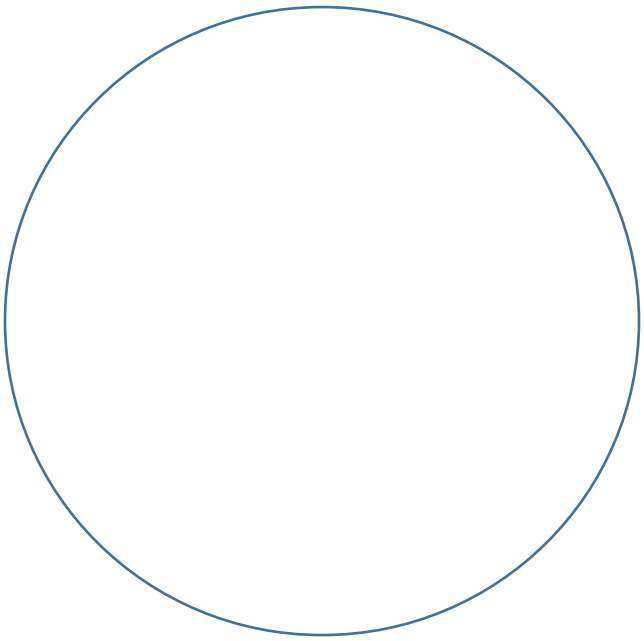

Onion

4.

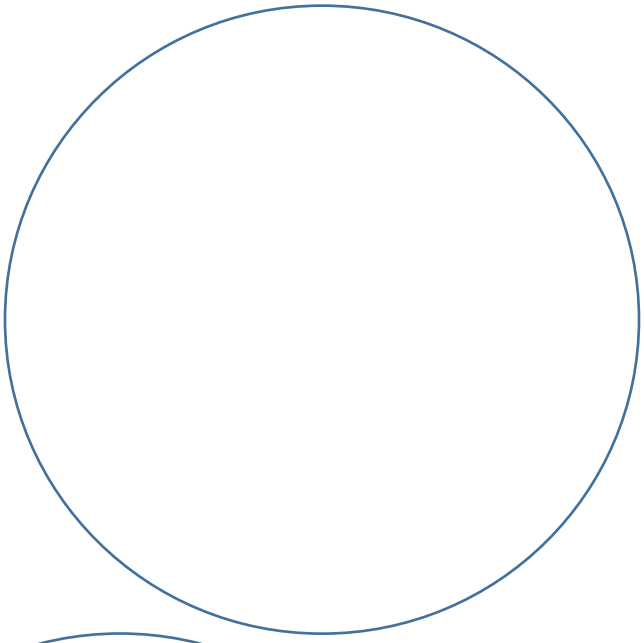

Epithelial cheek cells (human)

5.

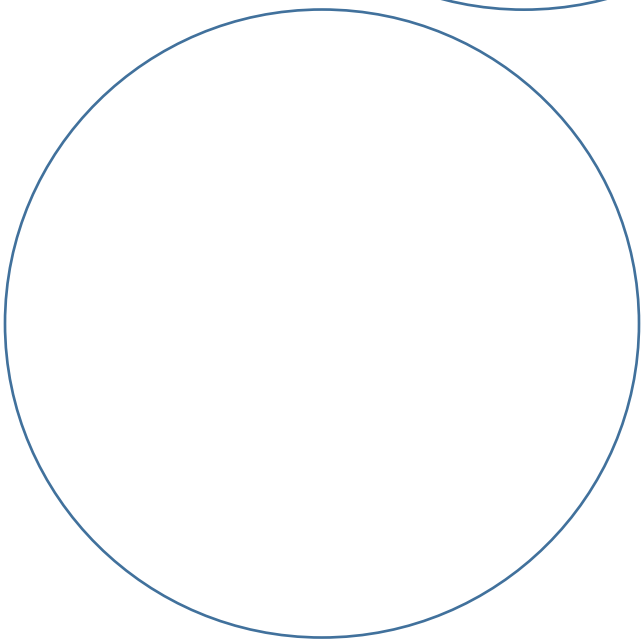

Elective

Be sure to label

and indicate magnification